Rossmoyne Senior High School

Semester Two Examination, 2020

Question/Answer booklet

MATHEMATICS APPLICATIONS UNITS 3&4

Section Two: Calculator-assumed

If required by your examination administrator, please place your student identification label in this box

WA student number: In figures

In words _____

Teacher's name _____

Time allowed for this section

Reading time before commencing work: ten minutes
Working time: one hundred minutes

Number of additional answer booklets used (if applicable):

Materials required/recommended for this section

To be provided by the supervisor

This Question/Answer booklet
Formula sheet (retained from Section One)

To be provided by the candidate

Standard items: pens (blue/black preferred), pencils (including coloured), sharpener, correction fluid/tape, eraser, ruler, highlighters

Special items: drawing instruments, templates, notes on two unfolded sheets of A4 paper, and up to three calculators approved for use in this examination

Important note to candidates

No other items may be taken into the examination room. It is **your** responsibility to ensure that you do not have any unauthorised material. If you have any unauthorised material with you, hand it to the supervisor **before** reading any further.

Structure of this paper

Section	Number of questions available	Number of questions to be answered	Working time (minutes)	Marks available	Percentage of examination
Section One: Calculator-free	8	8	50	52	35
Section Two: Calculator-assumed	13	13	100	98	65
				Total	100

Instructions to candidates

1. The rules for the conduct of examinations are detailed in the school handbook. Sitting this examination implies that you agree to abide by these rules.

2. Write your answers in this Question/Answer booklet preferably using a blue/black pen.
Do not use erasable or gel pens.

3. You must be careful to confine your answers to the specific question asked and to follow any instructions that are specific to a particular question.

4. Show all your working clearly. Your working should be in sufficient detail to allow your answers to be checked readily and for marks to be awarded for reasoning. Incorrect answers given without supporting reasoning cannot be allocated any marks. For any question or part question worth more than two marks, valid working or justification is required to receive full marks. If you repeat any question, ensure that you cancel the answer you do not wish to have marked.

5. It is recommended that you do not use pencil, except in diagrams.

6. Supplementary pages for planning/continuing your answers to questions are provided at the end of this Question/Answer booklet. If you use these pages to continue an answer, indicate at the original answer where the answer is continued, i.e. give the page number.

7. The Formula sheet is not to be handed in with your Question/Answer booklet.

Markers use only		
Question	Maximum	Mark
9	5	
10	6	
11	6	
12	10	
13	7	
14	7	
15	7	
16	8	
17	10	
18	11	
19	7	
20	7	
21	7	
S2 Total	98	
S2 Wt (×0.6633)	65%	

DO NOT WRITE IN THIS AREA AS IT WILL BE CUT OFF

Section Two: Calculator-assumed **65% (98 Marks)**

This section has **thirteen** questions. Answer **all** questions. Write your answers in the spaces provided.

Working time: 100 minutes.

Question 9

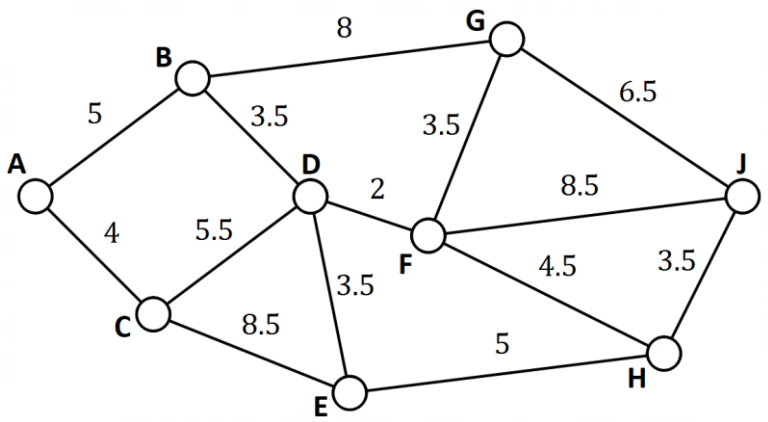

(5 marks)

The weights on the edges of the graph below are the flight times in hours between adjacent airports, represented by the vertices labelled A - J.

(a) Determine the minimum total flight time between airport A and airport J. (2 marks)

(b) When planning a journey, a traveller allows 45 minutes at each airport on their route, including the first and last, to allow for check in, transfers, baggage collection and so on. Determine the quickest route for this traveller from airport A and airport J and state their total journey time. (3 marks)

DO NOT WRITE IN THIS AREA AS IT WILL BE CUT OFF

Question 10 **(6 marks)**

(a) Connected graphs G_1 and G_2 are shown at right.

The adjacency matrices for G_1 and G_2 are M_1 and M_2 respectively.

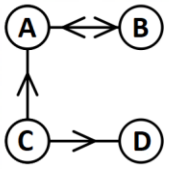

Graph G_1

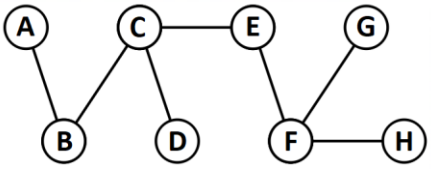

Graph G_2

(i) Construct matrix M_1. (2 marks)

(ii) Determine the number of entries in M_2 that are 0. (2 marks)

(b) The adjacency matrix for graph G_3 is $\begin{bmatrix} 0 & 0 & 1 & 1 \\ 1 & 0 & 2 & 0 \\ 1 & 1 & 0 & 1 \\ 1 & 2 & 1 & 0 \end{bmatrix}$.

State, with justification, whether G_3 is a simple graph. (2 marks)

DO NOT WRITE IN THIS AREA AS IT WILL BE CUT OFF

Question 11 **(6 marks)**

Using the declining balance method of depreciation, the value of an industrial machine at the end of its first year of use (year 1) is $\$63\ 000$ and at the end of year 2 is $\$55\ 125$.

The value of the machine in dollars at the end of year n can be modelled by the recurrence relation $V_{n+1} = 0.875V_n,\ V_1 = 63\ 000$.

(a) Show mathematically how to derive the value 0.875 in the recurrence relation from information in the question. (1 mark)

(b) Write the rule for the nth term of this sequence. (1 mark)

(c) At the end of which year is the machine first valued at less than $\$10\ 000$? Justify your answer. (2 marks)

(d) Determine the value of the machine when it was new (at the start of the first year) and hence calculate its total decline in value, to the nearest dollar, over its first eight years of use. (2 marks)

DO NOT WRITE IN THIS AREA AS IT WILL BE CUT OFF

Question 12 **(10 marks)**

A factory operates three consecutive eight-hour shifts A, B and C each day. The table below shows the number of workers who turned up late for each shift, together with a three-point moving average m.

Time period t	Day	Shift	Number late	Moving average m
1	Mon	A	48	–
2	Mon	B	60	$\boldsymbol{P}$
3	Mon	C	54	55
4	Tue	A	51	58
5	Tue	B	69	59
6	Tue	C	57	60
7	Wed	A	54	60
8	Wed	B	$\boldsymbol{Q}$	61
9	Wed	C	60	–

(a) Briefly describe the purpose of calculating a set of moving averages for a time series. (1 mark)

(b) Determine the value of P and the value of Q in the table above. (2 marks)

(c) Determine the centred six-point moving average for $t = 4$. (2 marks)

DO NOT WRITE IN THIS AREA AS IT WILL BE CUT OFF

(d) Determine the least-squares line to predict m from t using the three-point moving average given in the table. (2 marks)

Two of the seasonal indices for the above time series are shown in the table below.

Shift	A	B	C
Seasonal index	0.88		0.98

(e) Calculate the seasonal index for shift B. (1 mark)

(f) Forecast the number of late workers for the next A shift (on Thursday), using the least-squares line from (d) and making any necessary seasonal adjustment. (2 marks)

DO NOT WRITE IN THIS AREA AS IT WILL BE CUT OFF

Question 13 **(7 marks)**

A person has a credit card account with an outstanding debt of $\$3\ 244$ and the card provider charges interest at a rate of 16.29% per annum compounded daily.

(a) Determine their card debt in 28 days' time if the card is not used for any more purchases and no repayments are made. (2 marks)

The person can pay off their card debt using an unsecured loan from their bank at an interest rate of 16.5% compounded quarterly.

(b) Use effective interest rates to determine, with reasoning, whether the unsecured loan would be a better option for this person. (3 marks)

The person chose to pay off their card debt in full by taking out an 18 month secured loan for $\$3\ 244$ from a lender who compounds interest monthly. At the end of this time, the person must repay the principal and interest, a sum of $\$3\ 629$.

(c) Determine the interest rate charged by this lender. (2 marks)

DO NOT WRITE IN THIS AREA AS IT WILL BE CUT OFF

Question 14 **(7 marks)**

The temperature T_n, in degrees Celsius, of an oven n minutes after being turned on can be modelled by the recurrence relation $T_{n+1} = 0.9T_n + 20,\ T_0 = 18$.

(a) Use the recurrence relation to complete the following table to the nearest degree Celsius. (2 marks)

n	0	4	8	12	16	20
T_n						

(b)

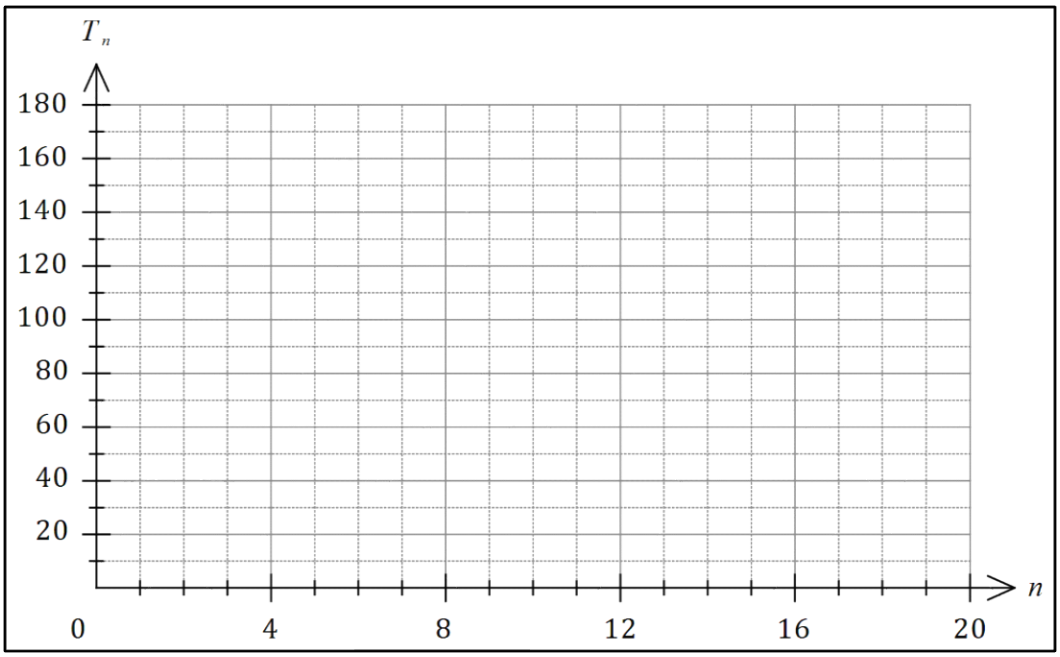

Plot the temperature of the oven at four-minute intervals on the axes below. (2 marks)

(c) State the value of n for which the temperature of the oven first exceeds $190\ °C$. (1 mark)

(d) Explain how the temperature of the oven changes in the long term. (2 marks)

DO NOT WRITE IN THIS AREA AS IT WILL BE CUT OFF

Question 15 **(7 marks)**

On 1 May 2020 Jem started a new job with an annual salary of $\$84\,000$. At that time, the balance of her superannuation fund from previous jobs was $\$65\,240$. Jem's new employer deposits a sum equal to 9.5% of her monthly salary into her fund on the last day of each month.

Interest on the balance of an individual's superannuation fund is added on the last day of each month, just before any deposits are made, and the fund advertises an interest rate of 6.6% per annum.

(a) Determine the balance of Jem's superannuation fund on 1 June 2020. (3 marks)

(b) Write a recursive relation for the balance T_n of Jem's superannuation fund n months after she started her new job. (2 marks)

(c) Calculate the expected increase in the balance of Jem's superannuation fund after she has been in her new job for two years if her circumstances do not change. (2 marks)

DO NOT WRITE IN THIS AREA AS IT WILL BE CUT OFF

Question 16 **(8 marks)**

The records of 267 people who were hospitalised with an injury following a road accident have been categorised by road user group and main body region injured in the table below.

	Neck	Head	Thorax	Shoulder
Motorcyclist	2	8	7	30
Car occupant	53	66	61	40

(a) Determine what percentage of those hospitalised were car occupants. (1 mark)

(b) State the most common main body region injured by car occupants and what percentage of car occupants had this body region recorded as their main injury. (2 marks)

(c) Complete the following table of row percentages, rounding to the nearest whole number. (3 marks)

(%)	Neck	Head	Thorax	Shoulder
Motorcyclist	4			
Car occupant	24			

(d) Do the records suggest the presence of an association between the categorical variables? Justify your answer. (2 marks)

DO NOT WRITE IN THIS AREA AS IT WILL BE CUT OFF

Question 17

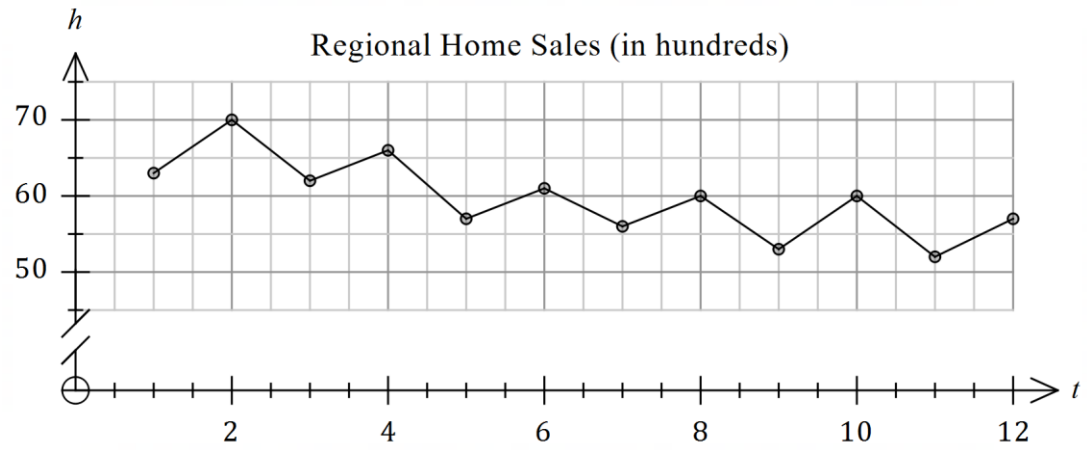

(10 marks)

Data for the number of regional home sales per quarter, rounded to the nearest hundred homes, is shown in the table below.

t	Year	Quarter	Sales (h), in hundreds	Quarterly mean	Sales as percentage of quarterly mean
1	2015	1	63	$\boldsymbol{A}$	96.6
2		2	70		107.3
3		3	62		95.0
4		4	66		101.1
5	2016	1	57	58.5	97.4
6		2	61		$\boldsymbol{B}$
7		3	56		95.7
8		4	60		102.6
9	2017	1	53		95.5
10		2	$\boldsymbol{C}$		108.1
11		3	52		93.7
12		4	57		102.7

(a) Describe the trend and seasonality of this data. (2 marks)

DO NOT WRITE IN THIS AREA AS IT WILL BE CUT OFF

(b) Calculate the value of A, the value of B and the value of C in the table. (4 marks)

(c) Determine the deseasonalised number of home sales in the region in the third quarter of 2015. (3 marks)

(d) Forecast the actual number of home sales in the region for the third quarter of 2018 given that the least-squares trend line for the deseasonalised data indicates that the number of home sales to be $5\ 070$ at that time. (1 mark)

DO NOT WRITE IN THIS AREA AS IT WILL BE CUT OFF

Question 18 **(11 marks)**

The table below shows the percentage of all trips made using a bicycle x and a car y for nine countries. The correlation coefficient for the set of data is -0.89.

Country	A	B	C	D	E	F	G	H	I
Bicycle trips, x (%)	5	2	13	3	10	8	12	6	9
Car trips, y (%)	62	80	47	75	40	42	35	66	56

(a)

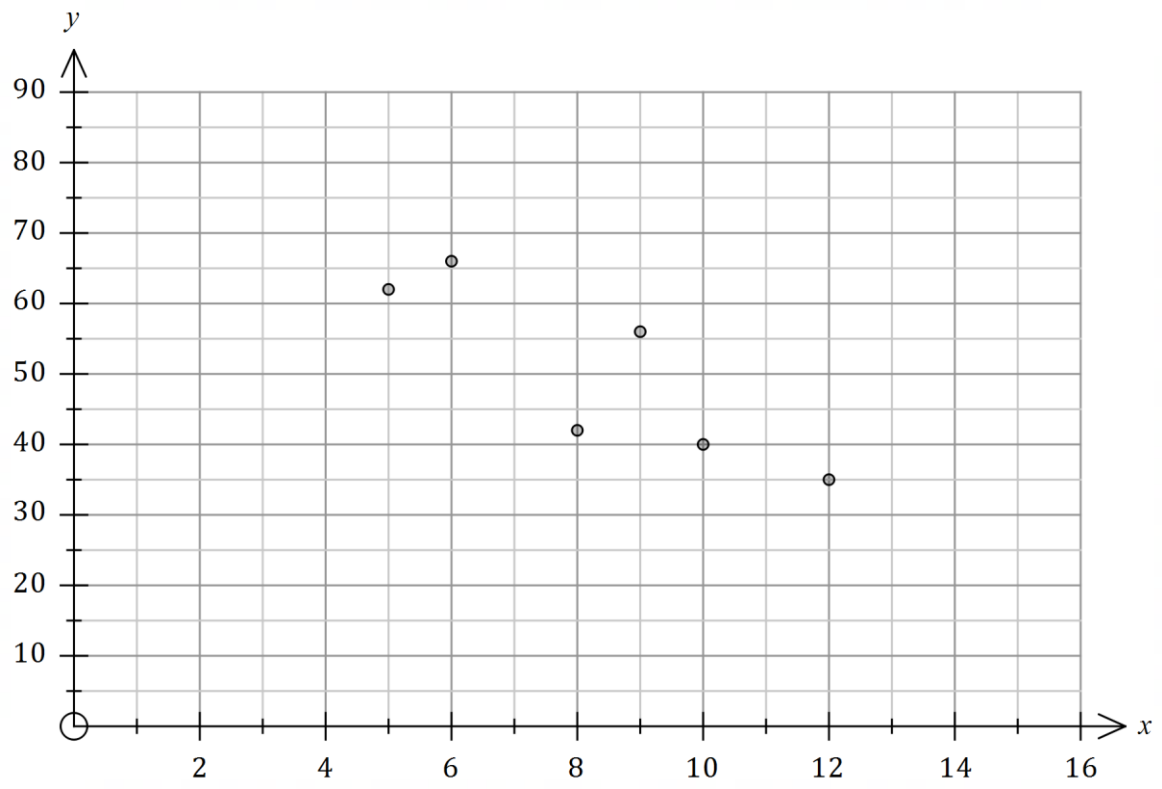

Add the three missing points to the scatterplot below. (2 marks)

(b) A journalist discussed the dataset in an article with the headline "Decreasing bicycle use causes increase in car use". Comment on this journalist's choice of headline. (2 marks)

DO NOT WRITE IN THIS AREA AS IT WILL BE CUT OFF

(c) Determine the equation of the least-squares line with x as the explanatory variable. (2 marks)

(d) In the context of the question

(i) interpret the intercept of the least-squares line. (1 mark)

(ii) interpret the slope of the least-squares line. (1 mark)

(e) In country K, 16% of all trips are made by bicycle. Predict the percentage of trips made using a car in this country and discuss factors related to the use of the fitted line that affect your confidence in this prediction. (3 marks)

DO NOT WRITE IN THIS AREA AS IT WILL BE CUT OFF

Question 19 **(7 marks)**

The balance of a savings account A_n in dollars after n monthly deposits have been made can be modelled by $A_{n+1} = 1.012A_n + 180,\ A_0 = 1\,500$.

(a) Determine

(i) the amount deposited each month. (1 mark)

(ii) the annual interest rate of the savings account. (1 mark)

(iii) the balance of the savings account after 6 monthly deposits have been made. (1 mark)

After the 300th monthly deposit, no further deposits are made.

(b) Calculate the total interest that the savings account received up to this time. (2 marks)

The accumulated balance still attracts interest, compounded monthly at the same rate, and is used to fund an annual perpetuity.

(c) Determine the amount of the annual perpetuity. (2 marks)

DO NOT WRITE IN THIS AREA AS IT WILL BE CUT OFF

Question 20 **(7 marks)**

Some consecutive terms of sequence A are shown in the following table.

n	4	5	6	7	8
A_n	55	49	43	37	31

(a) State the name given to this type of sequence and determine A_1, the first term of the sequence. (2 marks)

(b) Determine a rule for the nth term of sequence A in the form $A_n = m \times n + c$, where m and c are both constants. (2 marks)

The nth term of sequence B is B_n, so that $B_4 = A_{17}$ and $B_{10} = A_{12}$.

(c) Determine B_{14}. (3 marks)

DO NOT WRITE IN THIS AREA AS IT WILL BE CUT OFF

Question 21 **(7 marks)**

A company took out a business loan of $\$165\ 000$ at an interest rate of 9.66% per annum and made monthly repayments of $\$5\ 300$. The first few rows of a spreadsheet used by the company to track the loan balance is shown below.

Month, n	Balance at start of month n	Interest	Repayment	Balance carried forward
1	165 000.00	1 328.25	5 300.00	161 028.25
2	161 028.25	1 296.28	5 300.00	157 024.53
3	157 024.53	A	5 300.00	B

(a) Determine the value of A and the value of B in the spreadsheet. (2 marks)

A recurrence relation of the form $T_{n+1} = rT_n - d,\ T_1 = a$ can be used to model the balance of the loan at the start of month n.

(b) Determine the value of each of the constants r, d and a in the recurrence relation. (2 marks)

(c) Using a financial calculator, or otherwise, state

(i) the balance of the loan after 12 repayments. (1 mark)

(ii) the number of repayments required to repay the loan. (1 mark)

(iii) the minimum monthly repayment for the full amount of the loan to be repaid at the same interest rate in 24 equal repayments. (1 mark)

End of questions

DO NOT WRITE IN THIS AREA AS IT WILL BE CUT OFF

Supplementary page

Question number: _____

DO NOT WRITE IN THIS AREA AS IT WILL BE CUT OFF

© 2020 WA Exam Papers. Rossmoyne Senior High School has a non-exclusive licence to copy and communicate this document for non-commercial, educational use within the school. No other copying, communication or use is permitted without the express written permission of WA Exam Papers. SN085-166-2.